Name: _____

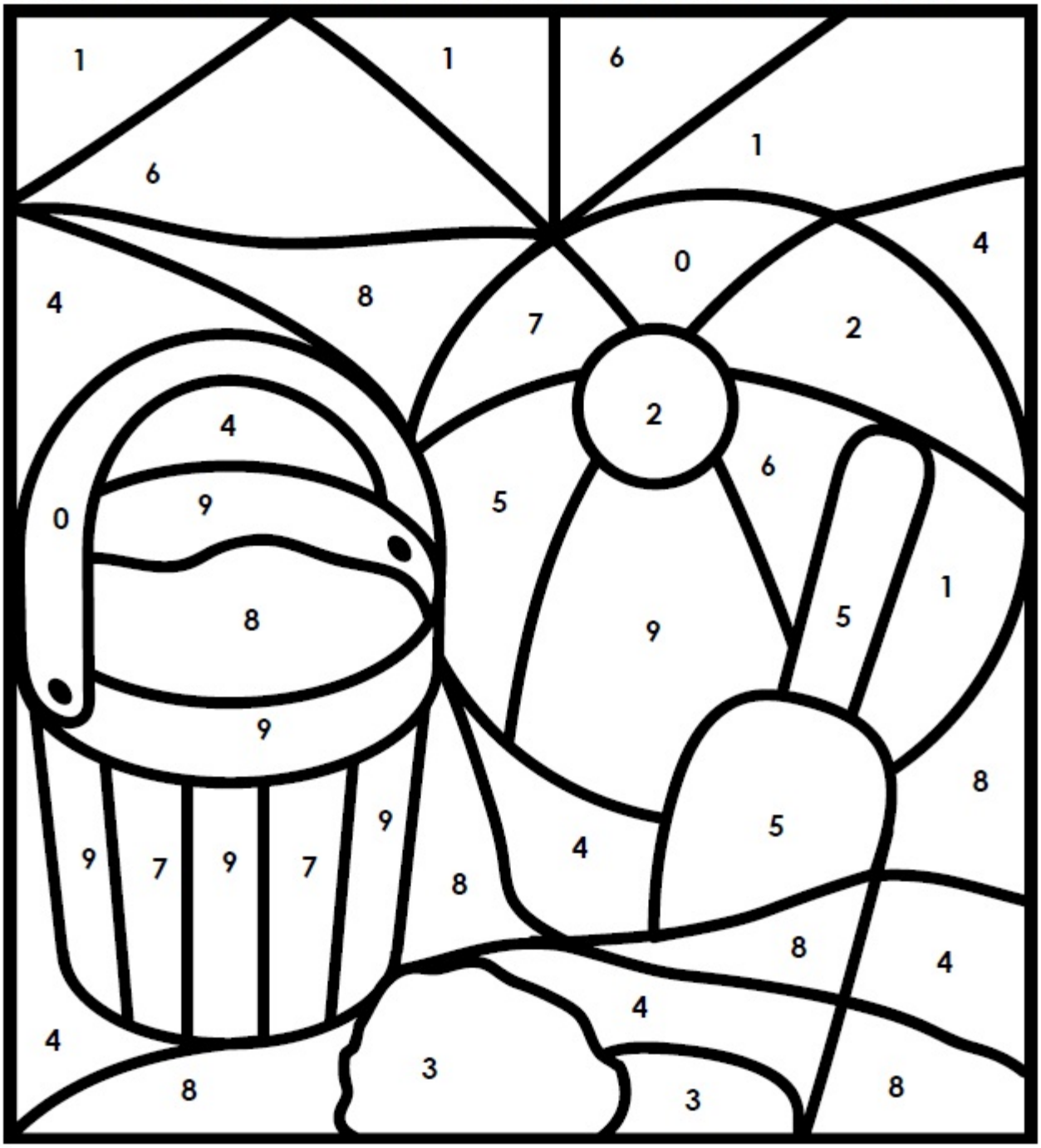

Write the sum for each addition fact. Then, color according to the key at the bottom.

Tan	4, 8	Purple	0
Grey	3	Green	2
Blue	1, 6	Orange	5
Red	9	Yellow	7

Downloaded from https://coloringnation.com/page/1980633