Name _____

Dr. Seuss Math

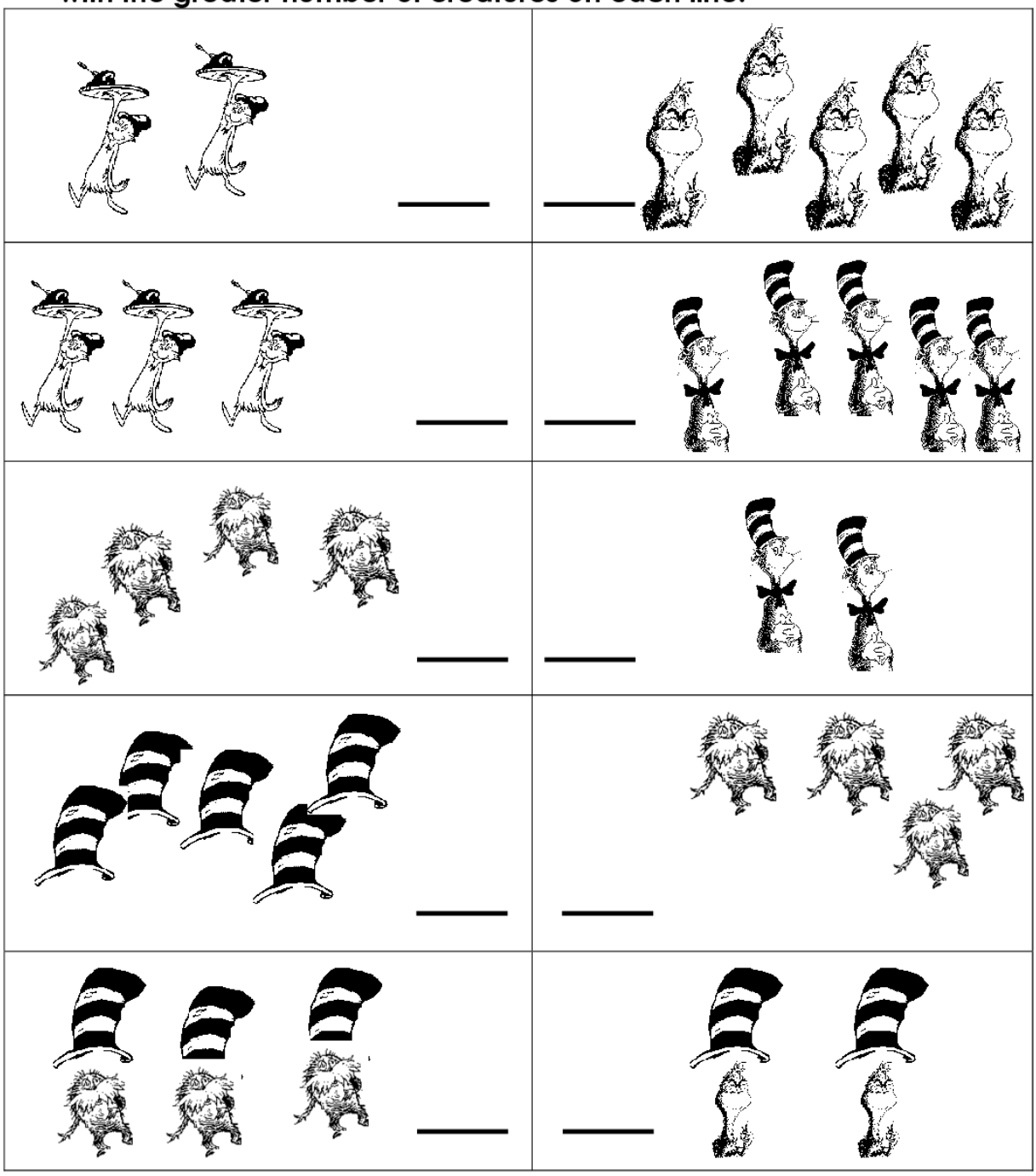

Write the number of Seuss characters for each box. Circle the set with the greater number of creatures on each line.

Downloaded from https://coloringnation.com/page/1786777